Measuring Lengths and Heights

We have been learning to use a ruler to measure lengths and heights in centimetres.

Use a ruler to measure these objects:

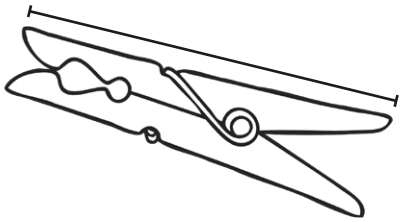

The peg is _____ cm

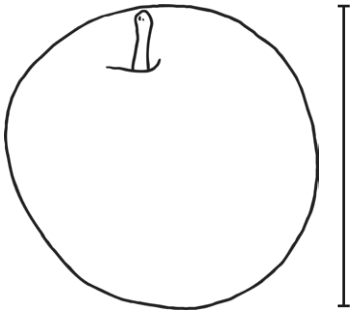

The apple is _____ cm

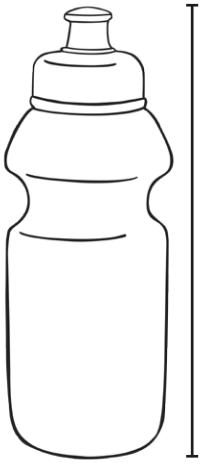

The bottle is _____ cm

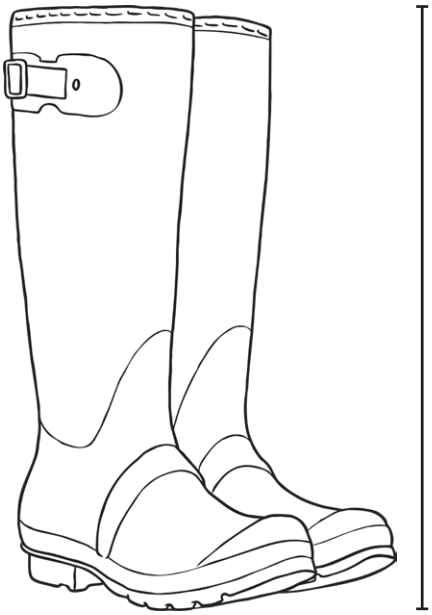

The wellies are _____ cm

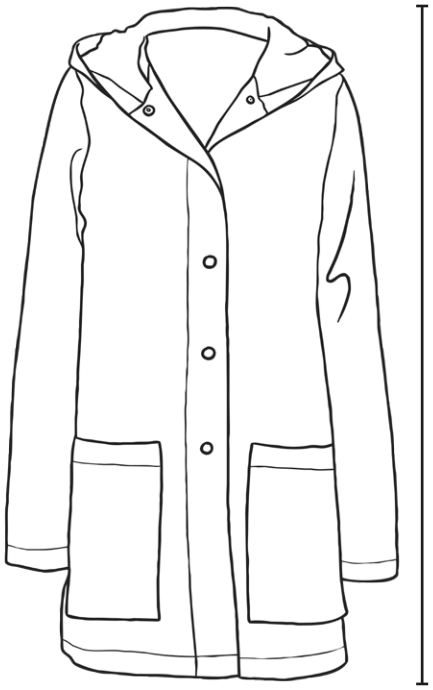

The raincoat is _____ cm

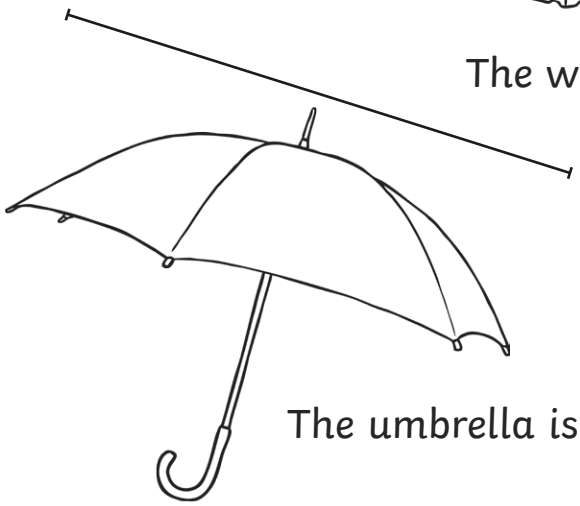

The umbrella is _____ cm

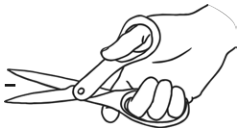

Cut out this ruler and use it to measure the objects.

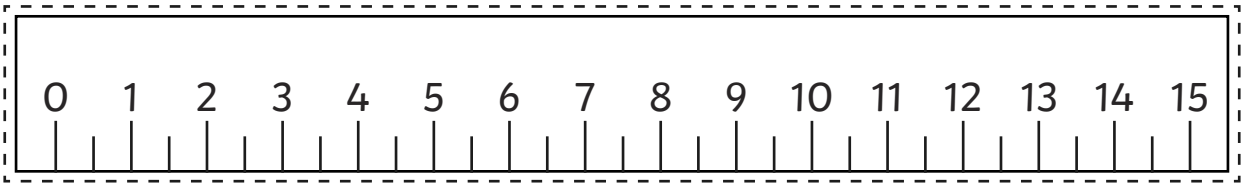